Application on polygons

education
Department of Education
FREE STATE PROVINCE

Application on polygons

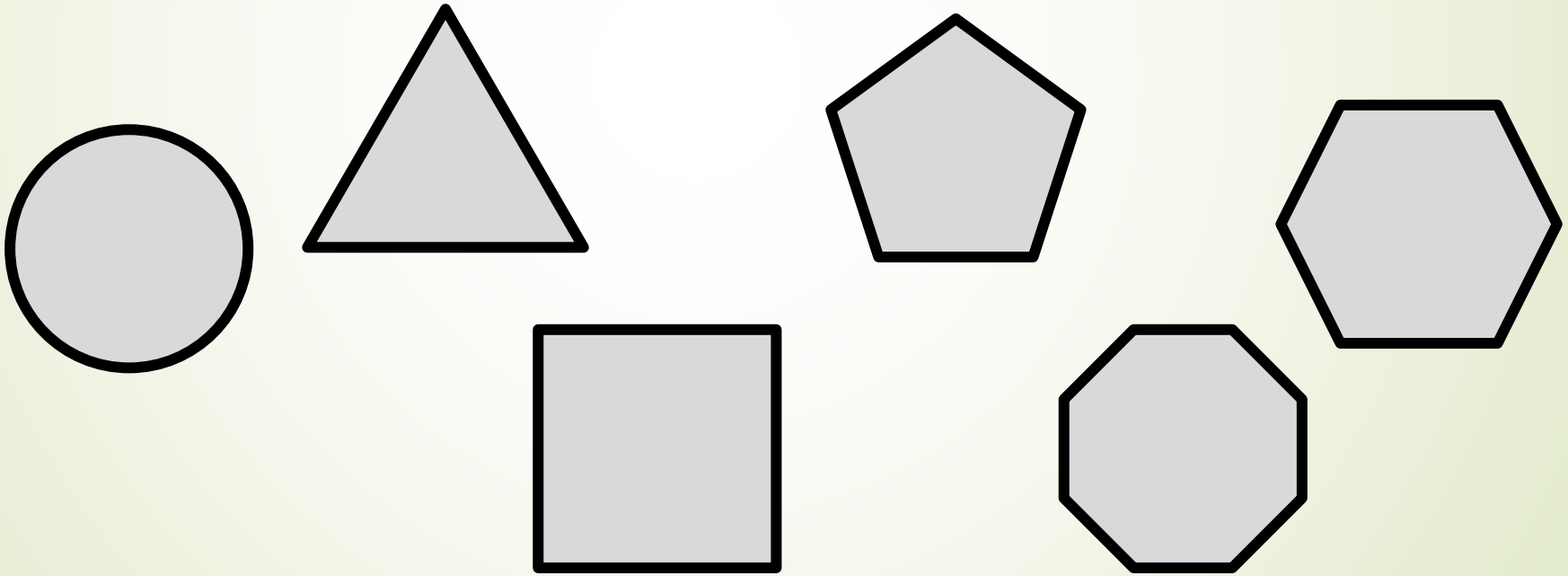

- By now are familiar with the construction of polygons

education
Department of Education
FREE STATE PROVINCE

Application on polygons

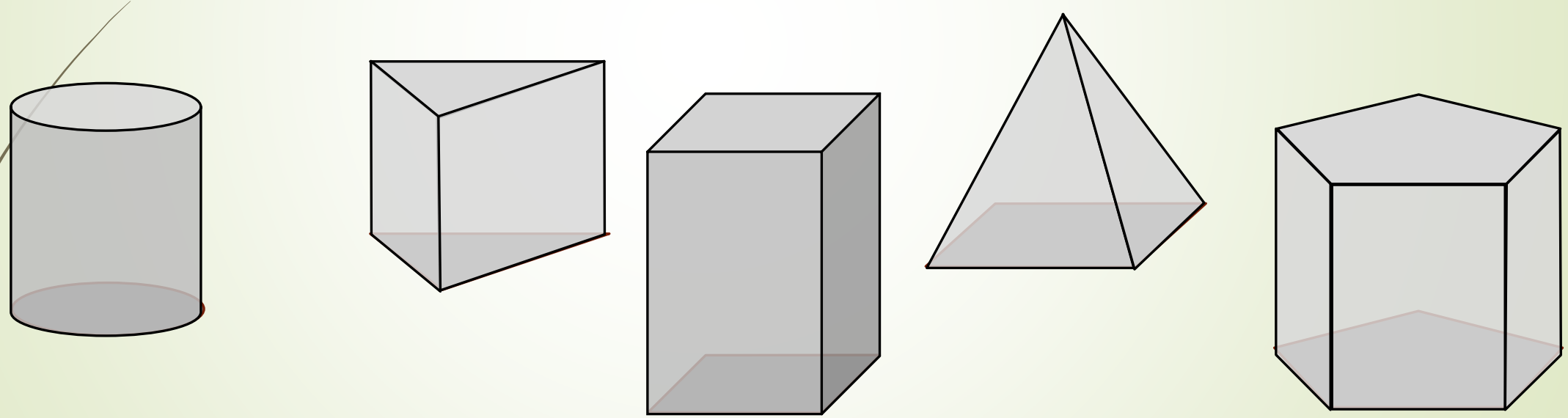

- Projecting right regular pyramids, prisms, cones and cylinders from polygons.

education
Department of Education
FREE STATE PROVINCE

Application on polygons

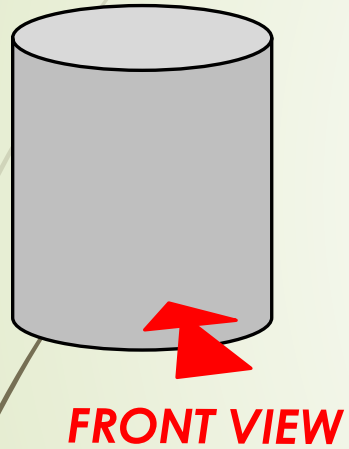

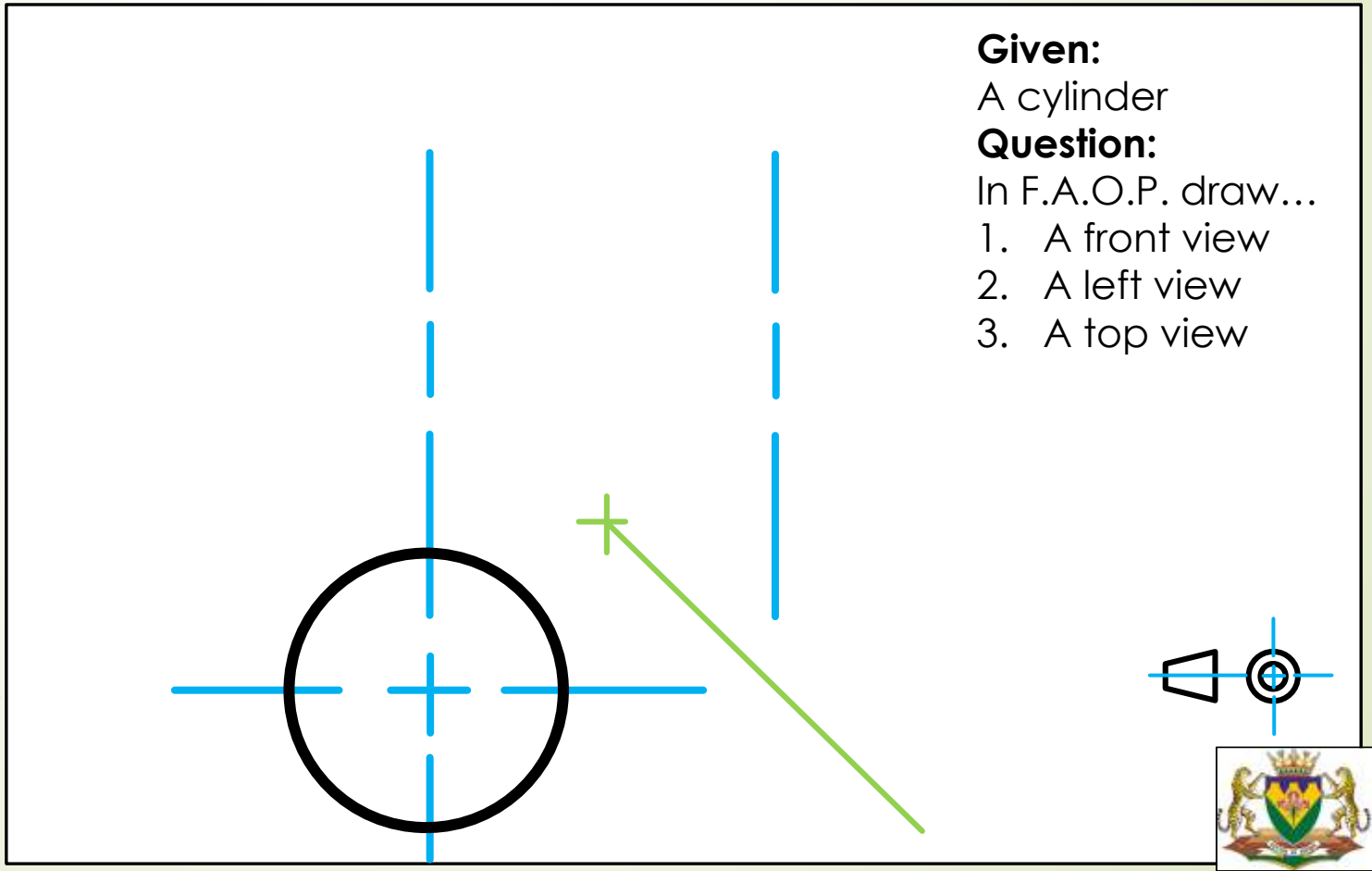

Given:
A cylinder
Question:
In F.A.O.P. draw…
1. A front view
2. A left view
3. A top view

education
Department of Education
FREE STATE PROVINCE

Application on polygons

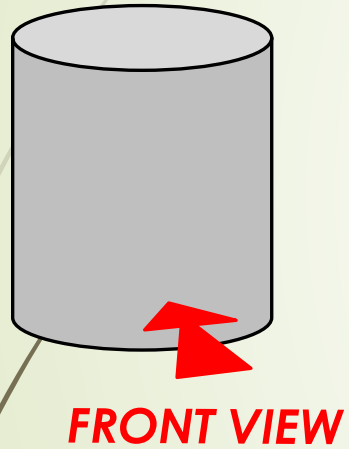

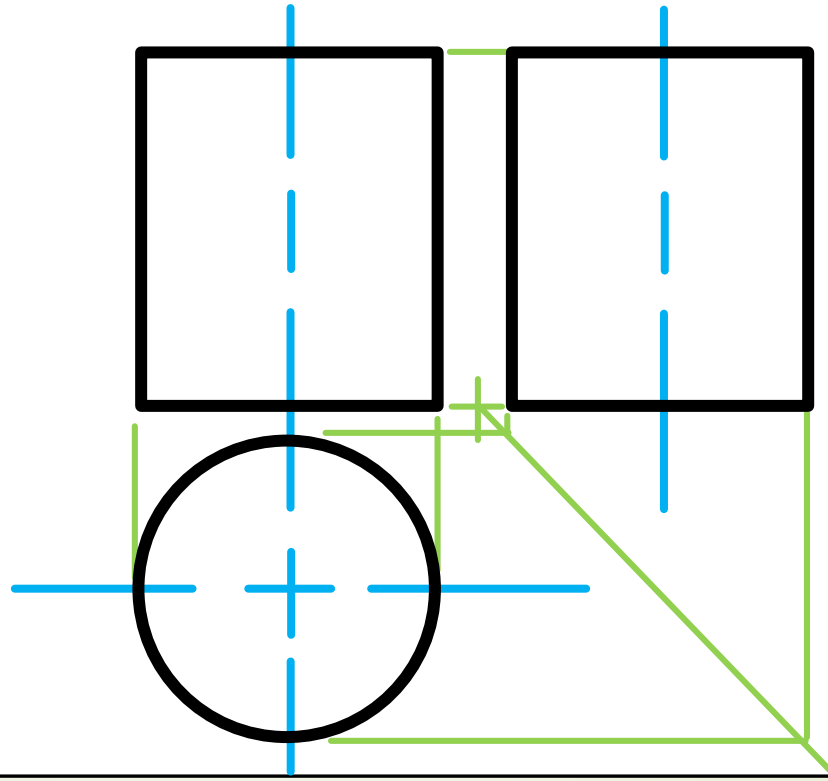

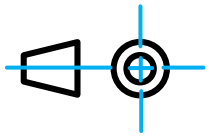

Given:
A cylinder
Question:
In F.A.O.P. draw…
1. A front view
2. A left view
3. A top view

education
Department of Education
FREE STATE PROVINCE

Application on polygons

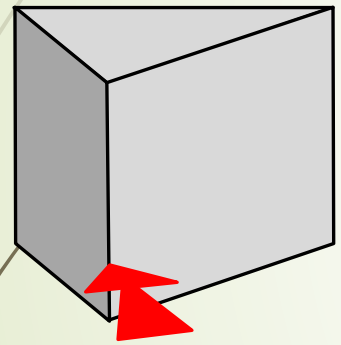

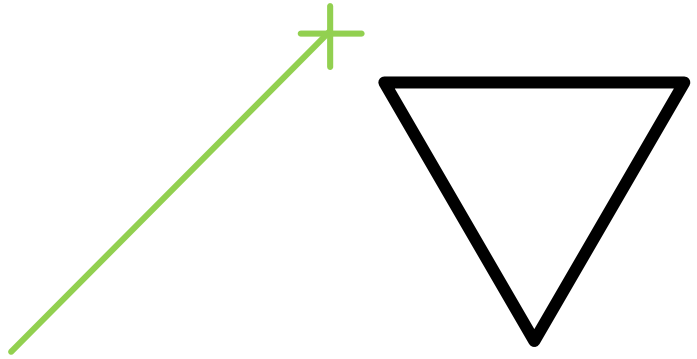

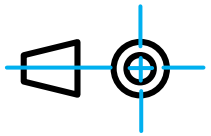

Given:
A triangular prism
Question:
In F.A.O.P. draw…
1. A front view
2. A right view
3. A top view

education
Department of Education
FREE STATE PROVINCE

Application on polygons

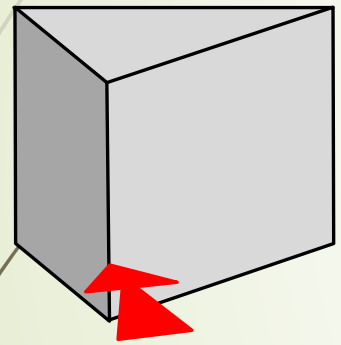

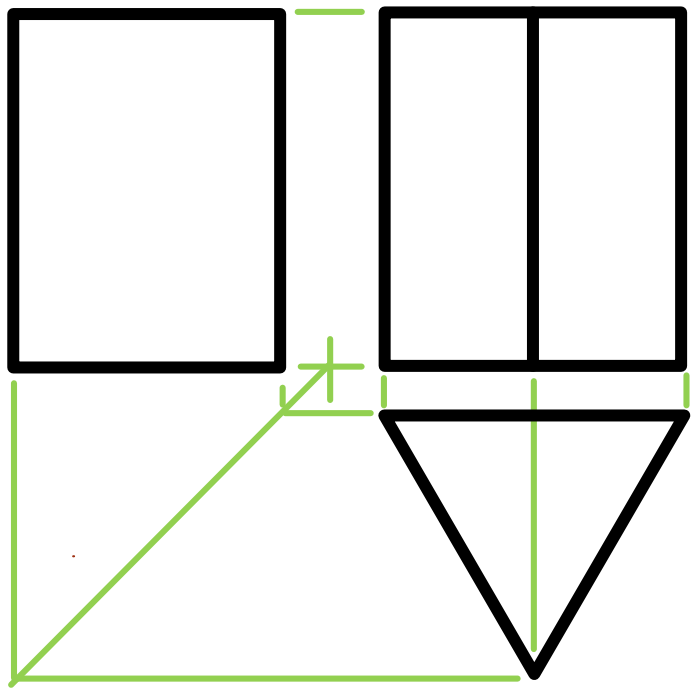

Given:
A triangular prism

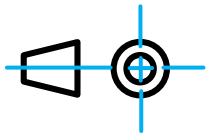

Question:
In F.A.O.P. draw…
1. A front view
2. A right view
3. A top view

education
Department of Education
FREE STATE PROVINCE

Application on polygons

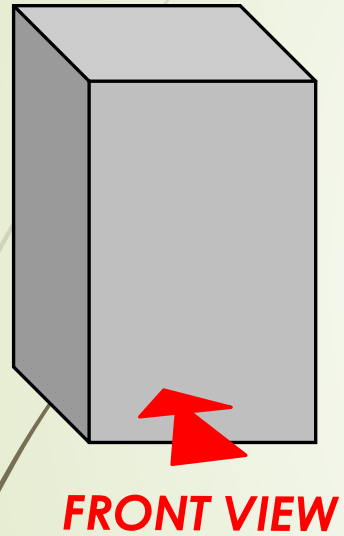

Given:
A square prism

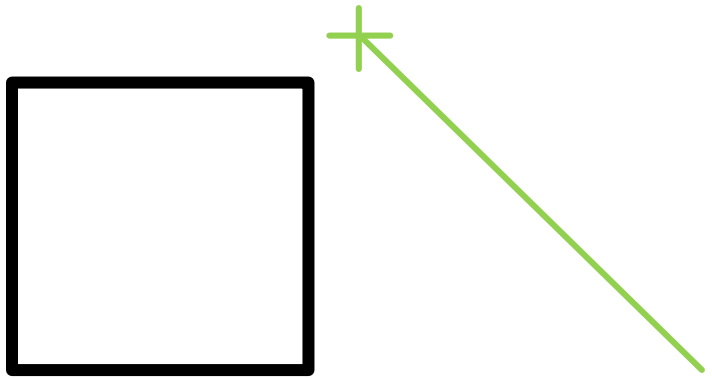

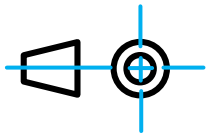

Question:
In F.A.O.P. draw…
1. A front view
2. A left view
3. A top view

education
Department of Education
FREE STATE PROVINCE

Application on polygons

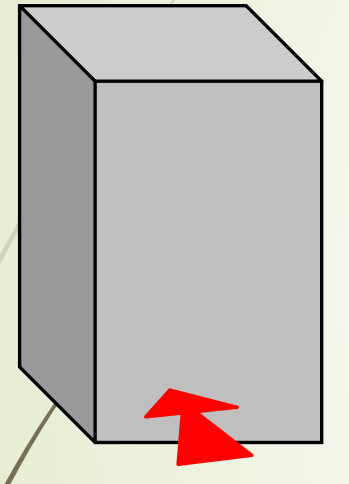

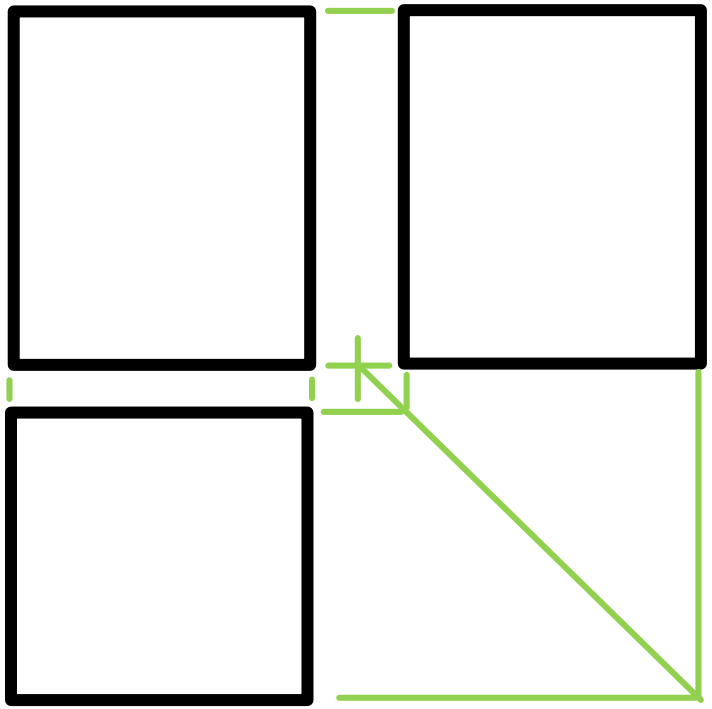

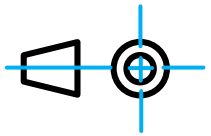

Given:
A square prism
Question:
In F.A.O.P. draw…
1. A front view
2. A left view
3. A top view

education
Department of Education
FREE STATE PROVINCE

Application on polygons

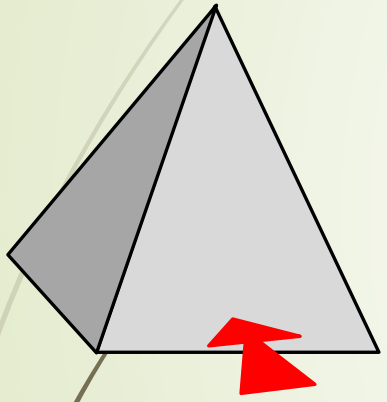

FRONT VIEW

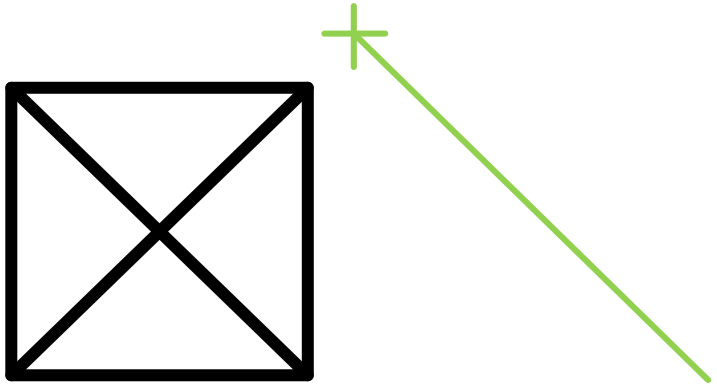

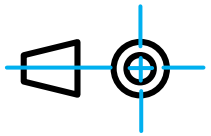

Given:
A square pyramid
Question:
In F.A.O.P. draw…
1. A front view
2. A left view
3. A top view

education
Department of Education
FREE STATE PROVINCE

Application on polygons

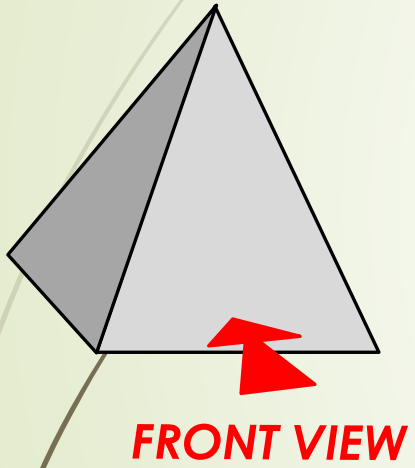

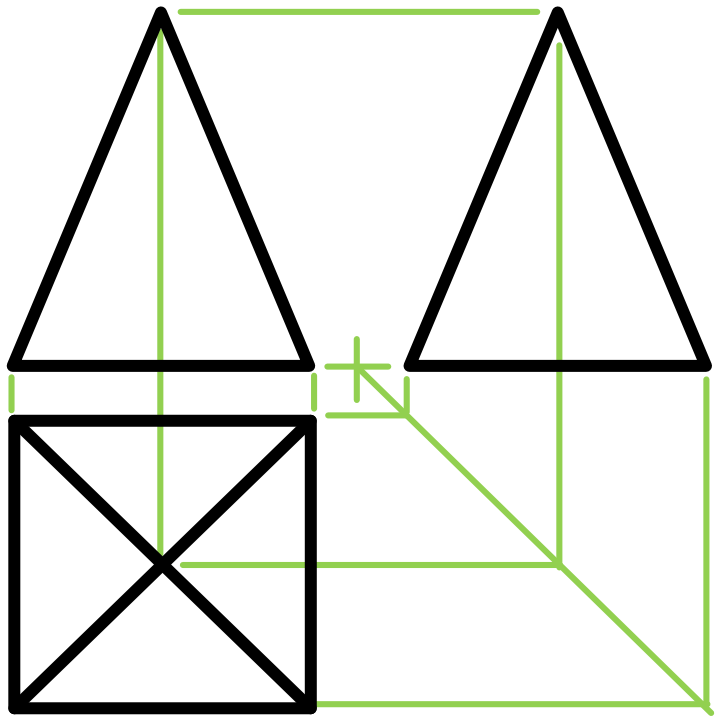

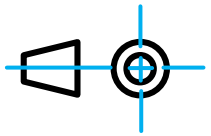

Given:
A square pyramid
Question:
In F.A.O.P. draw…
1. A front view
2. A left view
3. A top view

education
Department of Education
FREE STATE PROVINCE

Application on polygons

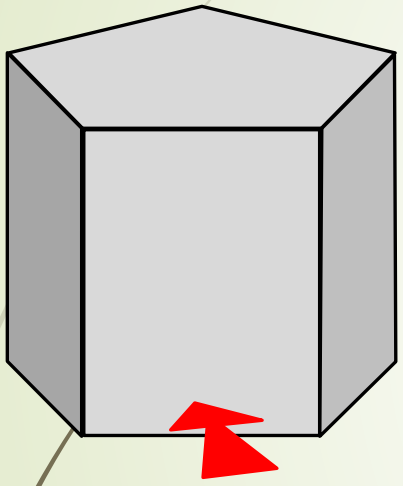

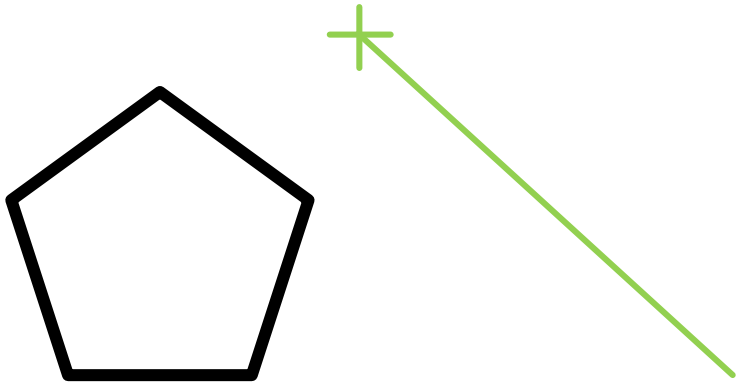

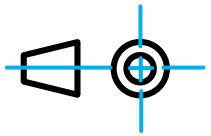

Given:
A pentagonal prism
Question:
In F.A.O.P. draw…
1. A front view
2. A left view
3. A top view

education
Department of Education
FREE STATE PROVINCE

Application on polygons

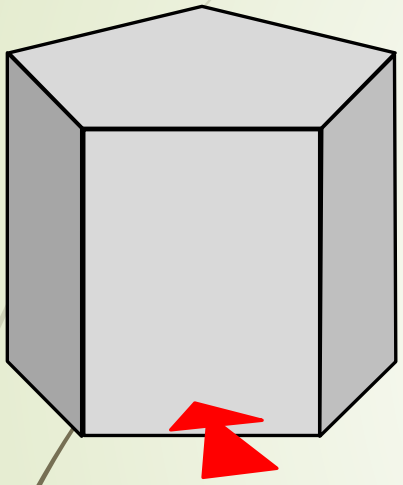

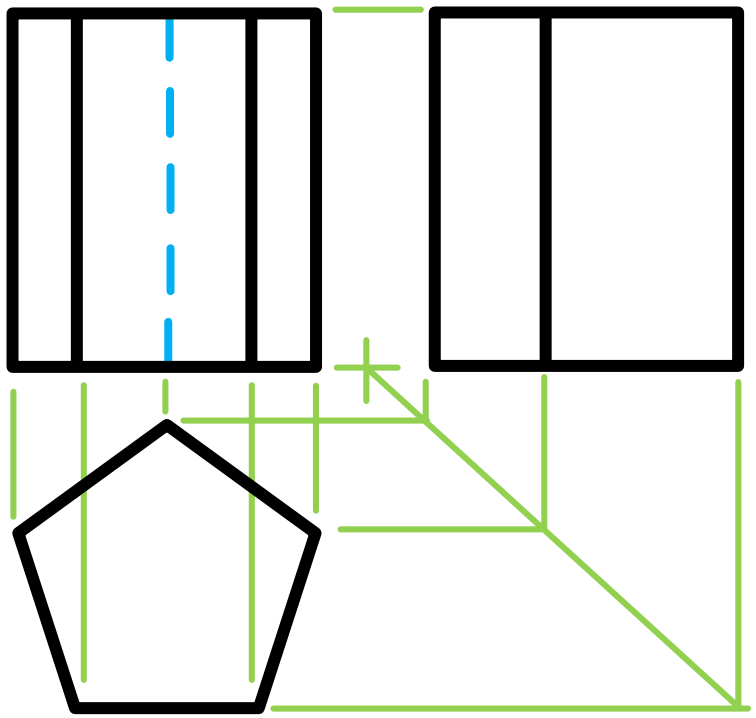

Given:
A pentagonal prism

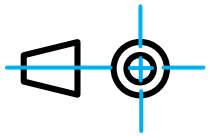

Question:
In F.A.O.P. draw…
1. A front view
2. A left view
3. A top view

education
Department of Education
FREE STATE PROVINCE